ACE

GO MATHS

STUDENT JOURNAL

SAMPLE PAGES

YEAR F

ORIGO EDUCATION

Count the number in each group. Then write the total.

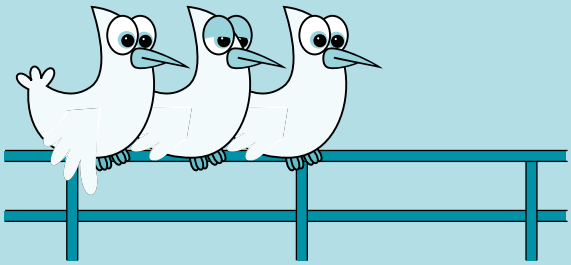

3 birds

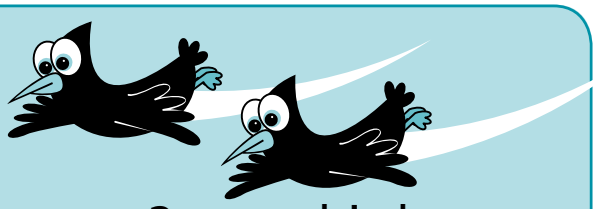

2 more birds

_____ birds altogether

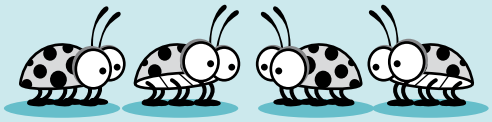

4 ladybirds

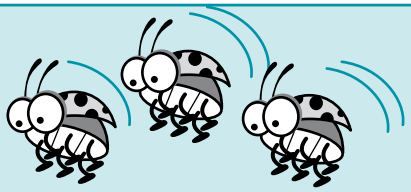

3 more ladybirds

_____ ladybirds altogether

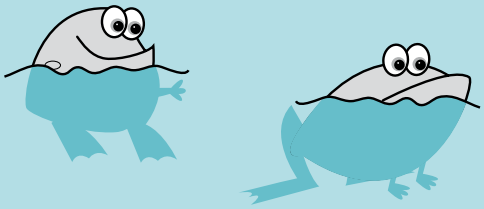

2 frogs

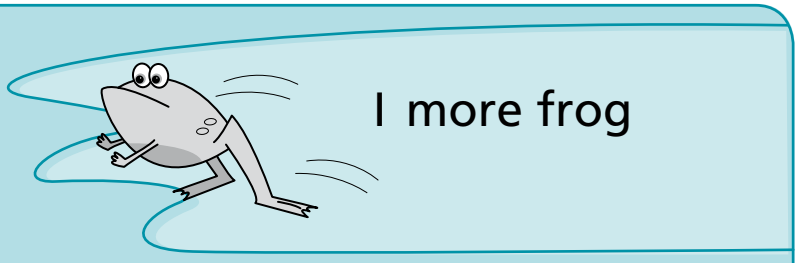

1 more frog

_____ frogs altogether

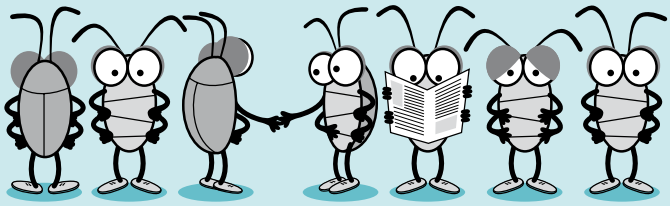

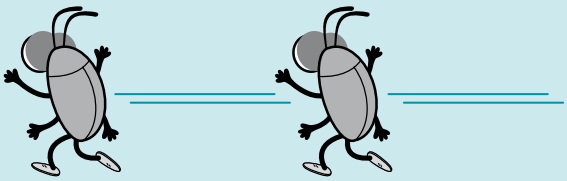

7 cockroaches

2 more cockroaches

_____ cockroaches altogether

© ORIGO Education.

TN **Have the students count the number in each group and then count the whole group before writing the total.**

Colour 2 groups. Then add.

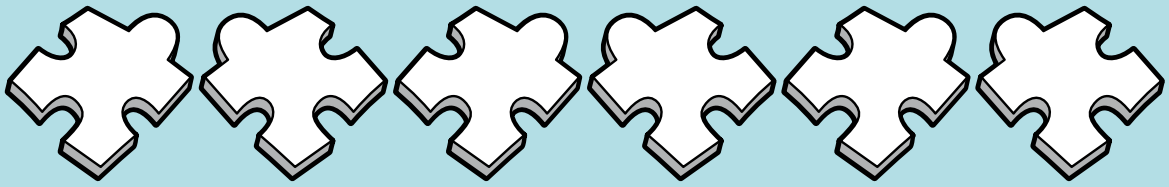

_____ add _____ makes _____

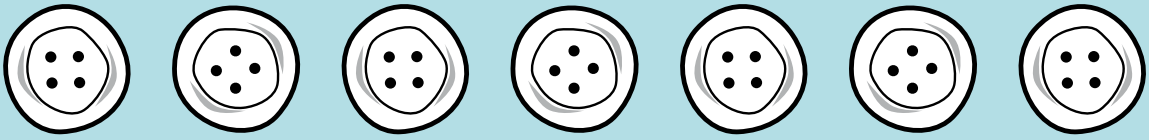

_____ add _____ makes _____

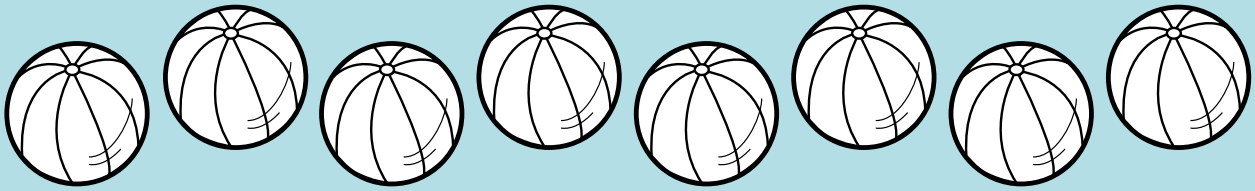

_____ add _____ makes _____

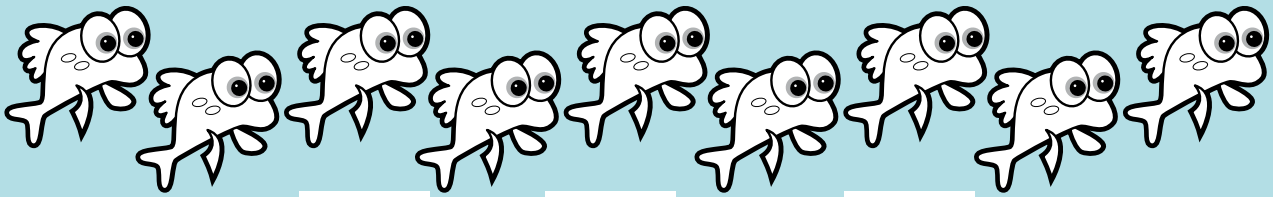

_____ add _____ makes _____

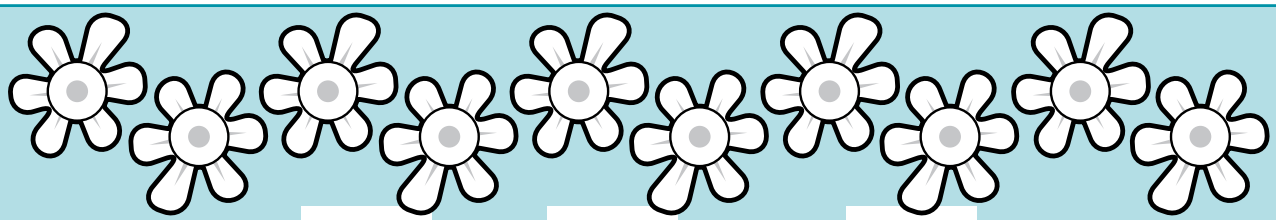

_____ add _____ makes _____

© ORIGO Education.

TN Have the students use two colours to show two groups. They then complete the addition sentence to show what they did.

Using Pictures To Add

Draw more faces. Then write the numbers.

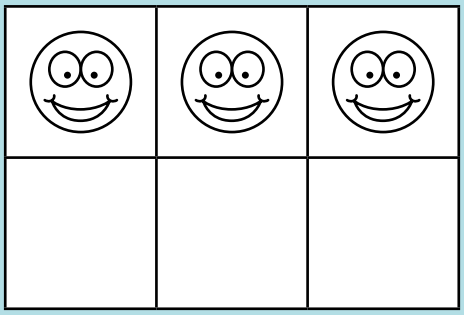

_____ add _____ is _____

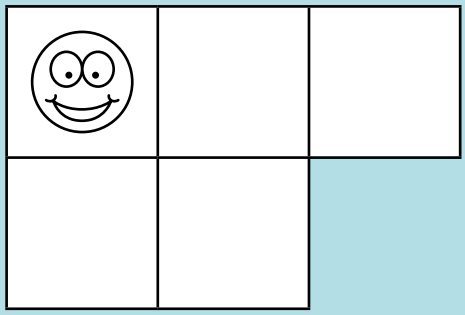

_____ add _____ is _____

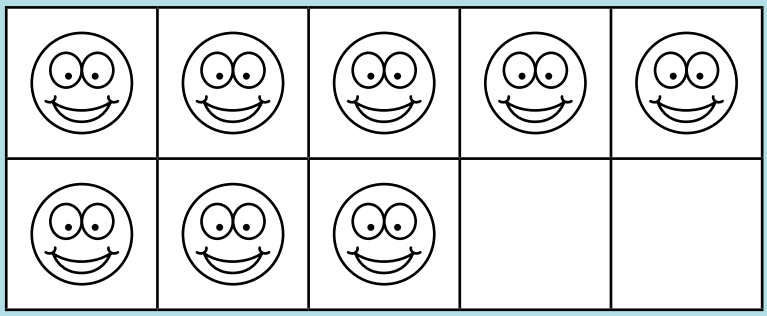

_____ add _____ is _____

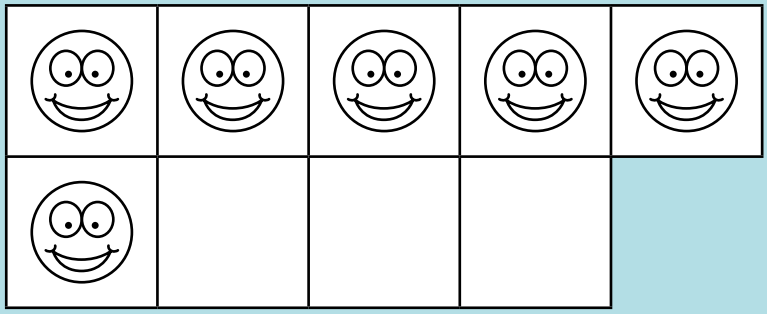

_____ add _____ is _____

© ORIGO Education.

TN

Have the students draw more faces to fill the grid.
They then write numbers to complete the addition sentence.

Completing Addition Sentences to Match Pictures

Write **add** to join the numbers.
Then write the total.

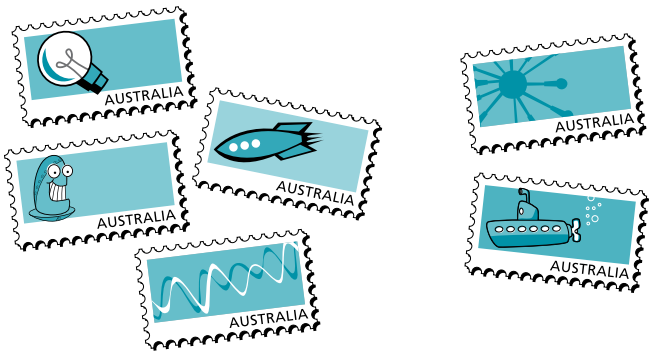

4 add 2 is _____

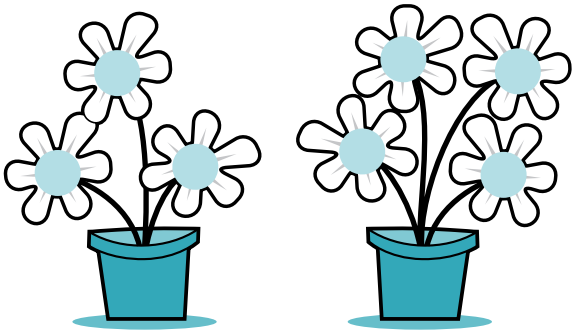

3 add 4 is _____

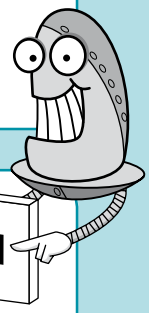

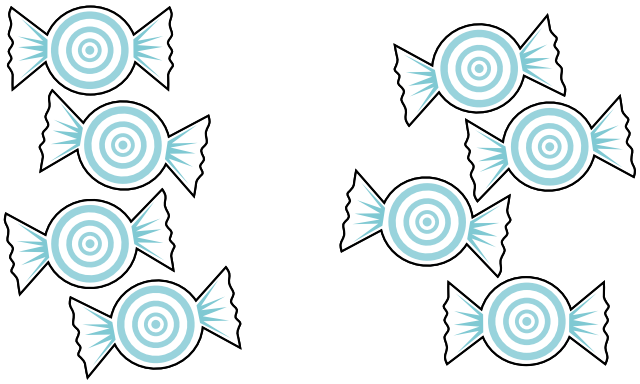

4 _____ 4 is _____

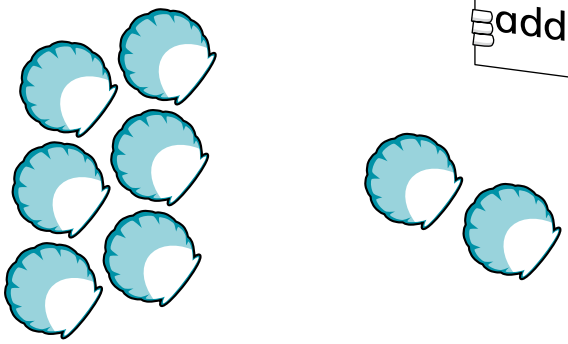

6 _____ 2 is _____

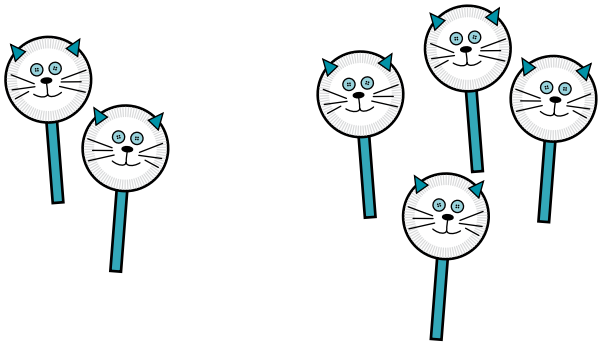

2 _____ 4 is _____

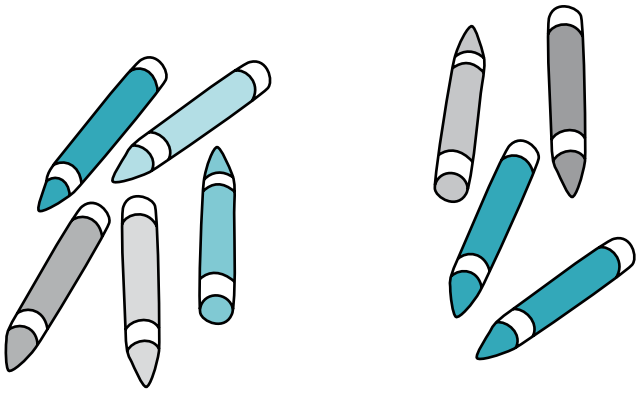

5 _____ 4 is _____

© ORIGO Education.

TN Have the students write 'add' and the total.

Using a Number Track to Add

Draw a jump to add 1 or 2. Then write the answer.

3 add 2 is _____

add 2

1	2	3	4	5	6	7	8	9	10

6 add 1 is _____

1	2	3	4	5	6	7	8	9	10

5 add 2 is _____

1	2	3	4	5	6	7	8	9	10

8 add 1 is _____

1	2	3	4	5	6	7	8	9	10

4 add 2 is _____

1	2	3	4	5	6	7	8	9	10

8 add 2 is _____

1	2	3	4	5	6	7	8	9	10

7 add 1 is _____

1	2	3	4	5	6	7	8	9	10

© ORIGO Education.

TN **Have the students draw a jump to add 1 or 2. They then write the answer.**